Label the Microscope

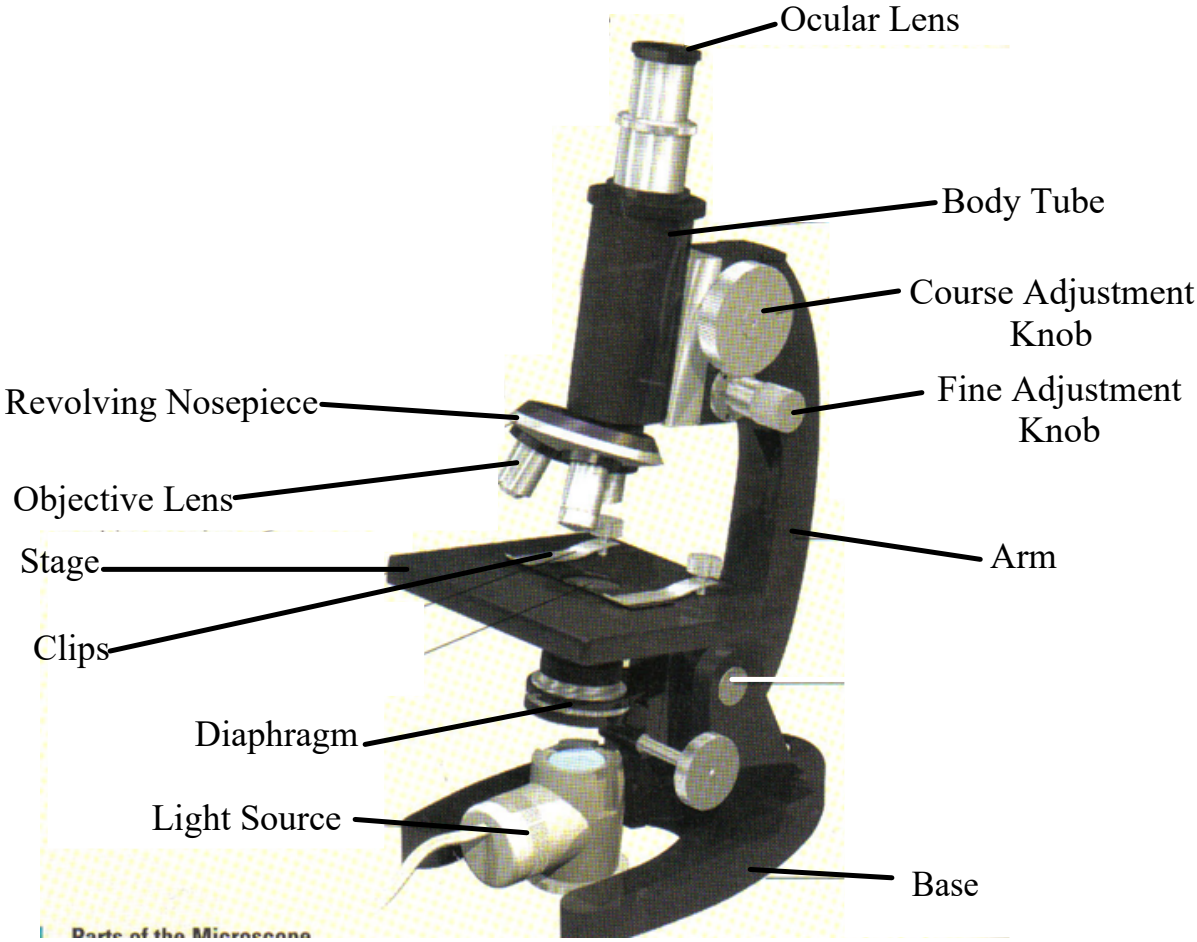

Complete Microscope Structure and Function Matching

Sep 12-1:58 PM

[redacted]

Answers
Science 9

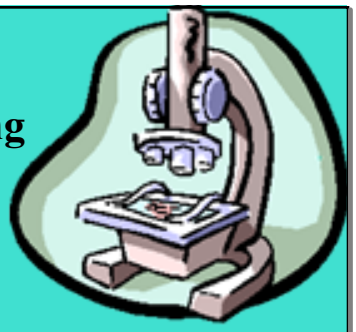

Parts of the Microscope Structure/Function Matching

1. D Where the slide is placed.

[redacted]

2. G Used to focus when using the low power objective.

[redacted]

3. K Magnifies the object or specimen by either 10X, 4X or 40X

[redacted]

4. I Supports upper parts of the microscope, used to carry microscope.

[redacted]

5. L Used to focus when using the high power objective.

[redacted]

6. E The lens you look through, also known as the eyepiece.

7. B Supports the microscope. [redacted]

8. H Used to hold the slide in place. [redacted]

9. F Opens and closes to change the amount of light reaching the object. [redacted]

10. J Rotates allowing the lens to be changed

11. A Supports the objective lenses

12. C Directs light to the object or specimen.