Telling time - 1 minute intervals

Grade 3 Time Worksheet

Write the time below each clock.

1. 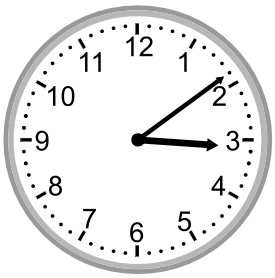

3:09

2. 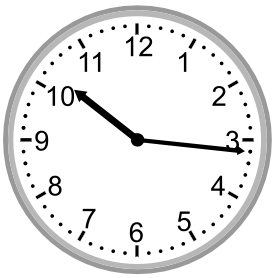

10:16

3. 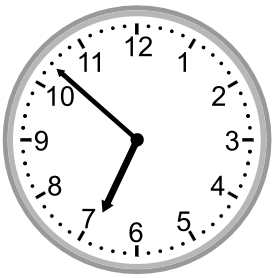

6:52

4. 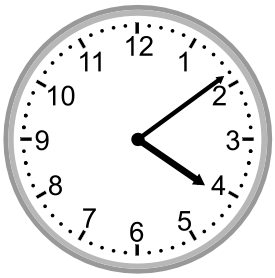

4:09

5. 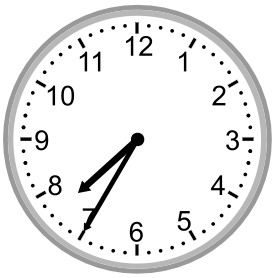

7:35

6. 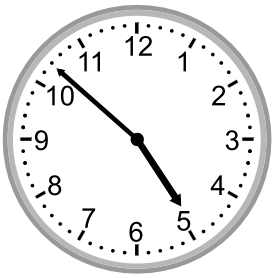

4:52

7. 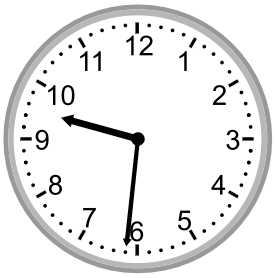

9:31

8. 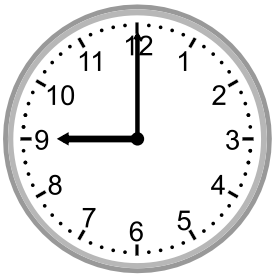

9:00

9. 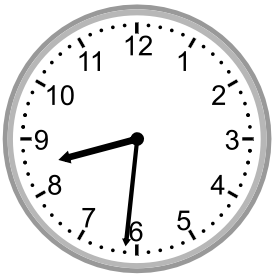

8:31

© www.k5learning.com