Warm Up

Date: Feb. 22

Ch. 7

Lesson 3
Day 2

can have part

can't have part of object

1) Would you use a line graph (continuous) or series of points(discrete) to display each set of data?

a. 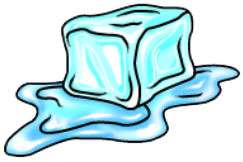

how long it takes an ice cube to melt

We can have part of time
Continuous

b. 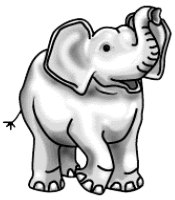

The weight of an elephant

Can have part of a weight so Continuous

c. 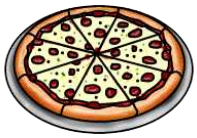

How many pizza's a person ate

2. Would you use a line graph or a series of points to display each set of data? Explain your choices.

a) the volume of milk in a glass as it is filled

Can have part of volume so Continuous.

b) the number of games won by the Vancouver Canucks each month in the 2007–2008 regular season

→ Can't have part of a win so Discrete.

c) the distance travelled by a mail carrier as she covers her route

Can have part of a distance so Continuous

SP3 Graph collected data and analyze the graph to solve problems.

SP4 Demonstrate an understanding of probability by: • identifying all possible outcomes of a probability experiment • differentiating between experimental and theoretical probability • determining the theoretical probability of outcomes in a probability experiment • determining the experimental probability of outcomes in a probability experiment • comparing experimental results with the theoretical probability for an experiment.

SCO: **SP3: Graph collected data and analyze the graph to solve problems.** [C, CN, PS]			
[C] Communication **[T]** Technology	**[PS]** Problem Solving **[V]** Visualization	**[CN]** Connections **[R]** Reasoning	**[ME]** Mental Math and Estimation

Scope and Sequence of Outcomes

Grade Five	Grade Six	Grade Seven
SP2 Construct and interpret double bar graphs to draw conclusions.	**SP3** Graph collected data and analyze the graph to solve problems.	**SP3** Construct, label and interpret circle graphs to solve problems.

Practice

1. For each graph below:
   - What is the title of the graph?
   - What does each axis show?
   - Why are the points not joined or joined? Are the data discrete or continuous?
   - What conclusions can you make from the graph?

a)

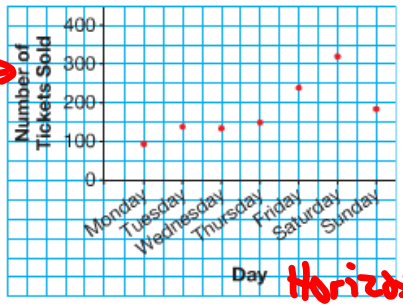

Number of Tickets Sold at the Local Theatre Over 1 Week

Ver→ Horizontal

b)

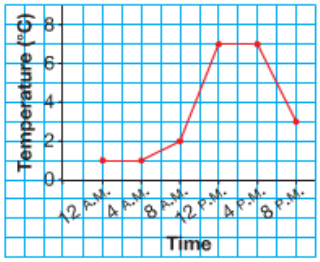

Temperature in Whistler, BC, April 7, 2008

2. Would you use a line graph or a series of points to display each set of data? Explain your choices.
   a) the temperature of a cup of boiling water as it cools
   b) the number of goals scored by Jarome Iginla over the last 10 weeks of the 2007–2008 season
   c) the mass of a puppy in its first year
   d) the distance travelled by a cross-country skier as she completes the course

Nathan's Growth

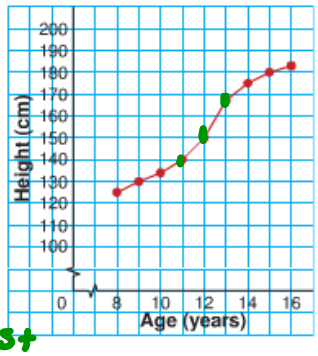

3. a) What does this line graph show?
   b) About how tall was Nathan at each age?
   - 8 years 125 • 12 years 150 • 15 years 180
   c) During which year did Nathan grow the most? 12-13
   The least? How does the graph show this?
   15 to 16 → Steepest of graph

We use a jagged line to indicate we are not showing all the numbers.

Nathan's growth over the ages of 8 to 16

Name _____ Date _____

Postage Stamps (reading Line Graphs)

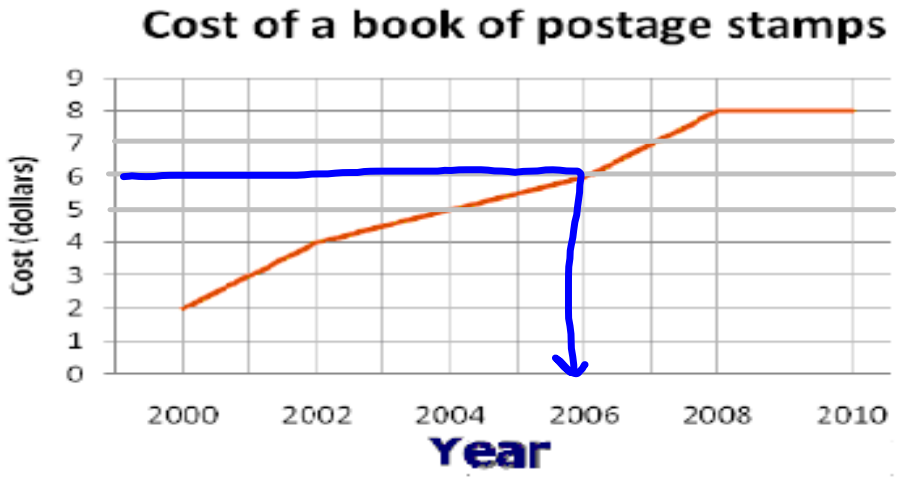

Directions: The graph above shows the cost of a book of postage stamps. Study the line graph and answer the following questions.

1. What was the cost of the book of stamps in 2002? $4

2. In which year was the cost of book of postage stamps $6? 2006

$2 $6

3. Did the book of stamps cost more in 2000 or in 2006?

It was more in 2006

4. By how many dollars was the book of postage stamps costlier in 2008 $8 than in 2004? $5

$8 - $5 = $3

5. What is the title of the graph? Cost of a postage stamp

6. What does the axis show?

Vertical axis shows cost
Horizontal axis shows years

7. Are the data discrete or continuous?

Continuous b/c it is connect and you can have part of money and time (years)

Class/Homework

Page 261-262

#3, #4. #5

Extra Practice 1 Interpret Graphs

Extra Practice 3 Interpret Graphs

3. a)

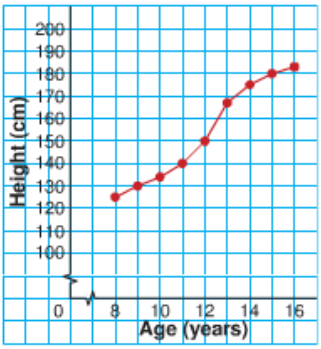

What does this line graph show?
   b) About how tall was Nathan at each age?
   - 8 years
   - 12 years
   - 15 years

   c) During which year did Nathan grow the most? The least? How does the graph show this?

We use a jagged line to indicate we are not showing all the numbers.

4. Look at the three graphs below.

i)

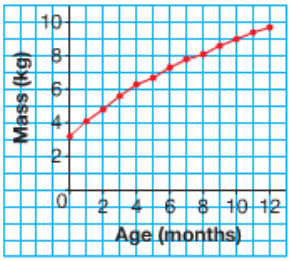

My Baby Sister's First Year

ii)

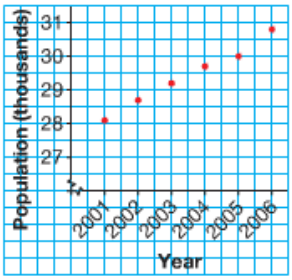

Population of Nunavut, 2001–2006

iii)

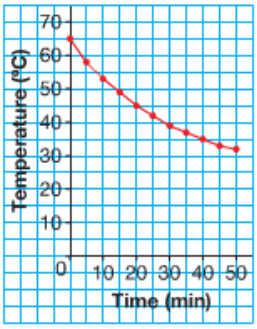

How My Hot Chocolate Cooled

   a) How are the graphs alike? How are they different?
   b) What conclusions can you make from each graph?

TIP

5.

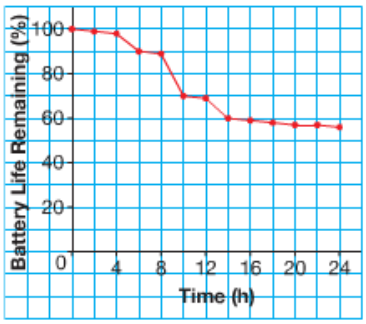

Marina measured the life left in her cell phone battery every two hours for 24 h. She used a line graph to display the data.
   a) What happened in the first 4 h?
   b) What happened between hours 4 and 6?
   c) How many times might Marina have used her cell phone? Explain.
   d) Between which two hours did Marina use her cell phone the most? How do you know?
   e) What percent of the battery life remained after 24 h?
   f) What other conclusions can you make from the graph?

My Cell Phone Battery

Attachments

Alphabet Experiment.docx

Blinking Experiment.docx

Spoon Experiment.docx

Interpret Graphs Extra Practice 1.doc

Interpret Graphs Extra Practice 3.doc