Pretest...when finished work on #4 - 11

Worksheet - Solving and Applications.pdf

#4.

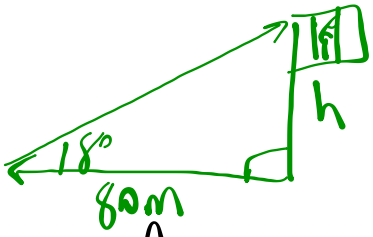

Angle of Elevation...
(Inclination)

$\tan 18° = \frac{h}{80}$

$80 \tan 18° = h$

$26m = h$

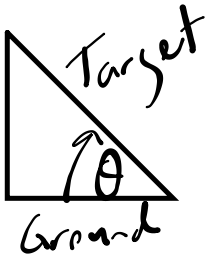

Angle of Depression...

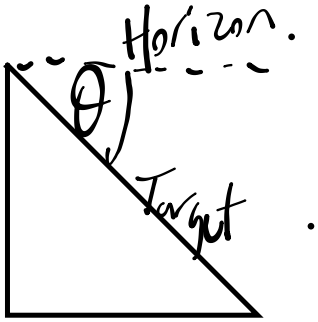

Attachments

Worksheet - Solving and Applications.pdf