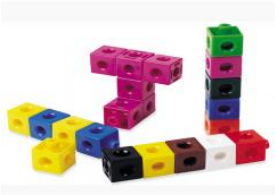

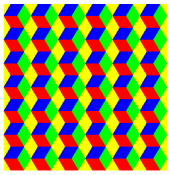

Unit 8: Geometry

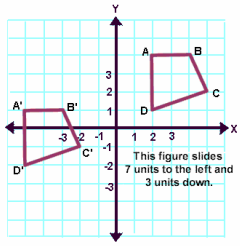

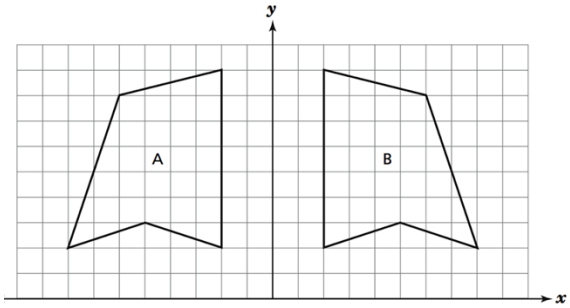

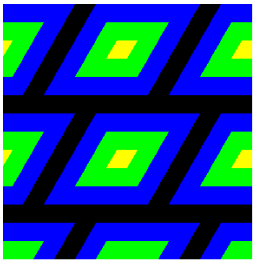

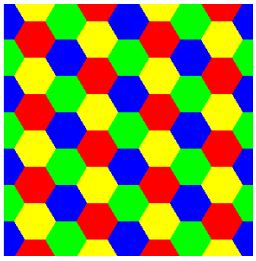

Time to review

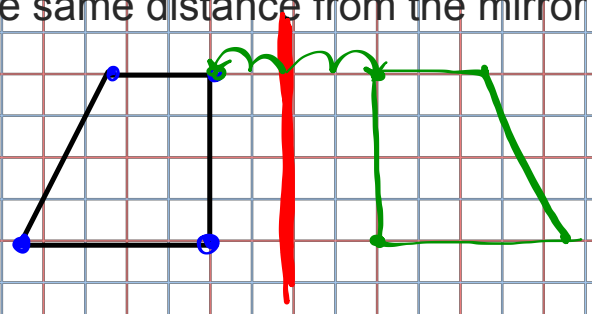

Reflection - given the line of reflection (Mirror) place POINTS the same distance from the mirror

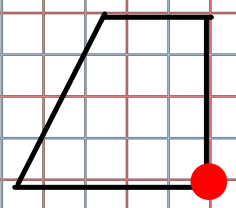

Rotation - redraw a picture by rotating the picture about a certain point. Rotations of 90º, 180º, 270º are easy to do. Focus on one line or use tracing paper to help.

- rotate 90°

- rotate 180°

rotate 270°

Translation (Slide) - uses right (R) or left (L) and up (U) or down (D)

R3 D2)

- Must move every point and then connect the dots to redraw the picture

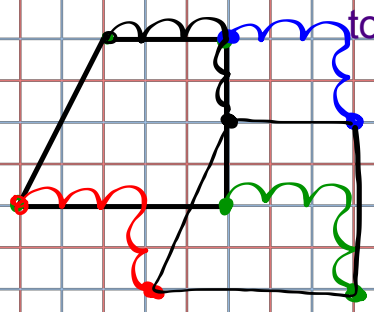

Reflection

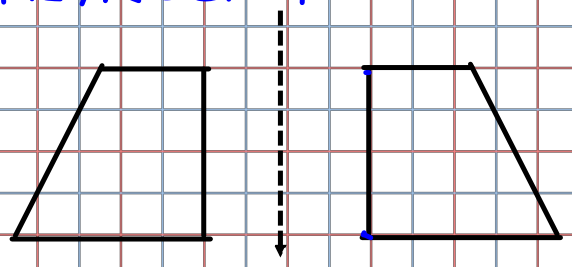

Rotation

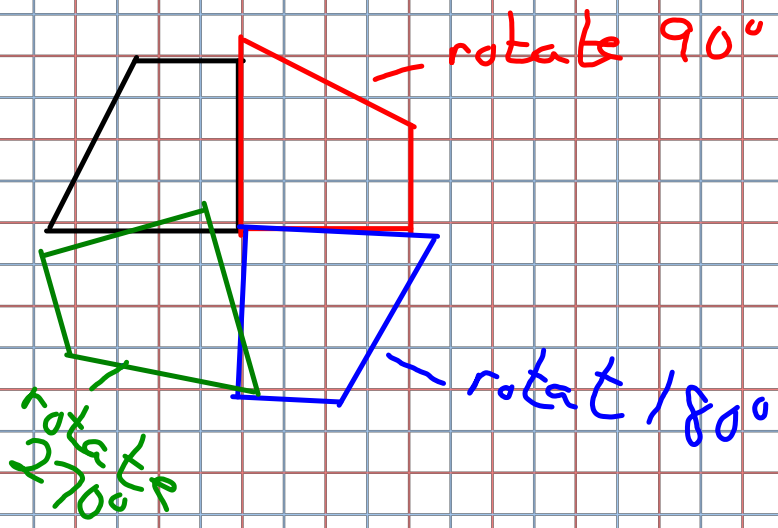

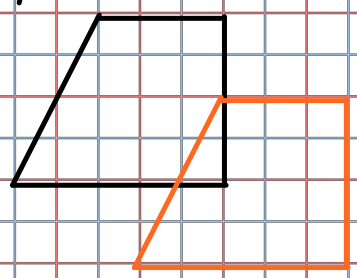

Translation (Slide)
(R3, D2)

Isometric Drawings

Isometric drawings involve showing the different views, front, side and top views, for different 3D objects. It also involves drawing a **mat plan**, which is the top view but it also indicates the number of blocks in each row.

For today, we will look at the different views and mat plan.

Draw the following views for the objects that are held up:

Ex 1)

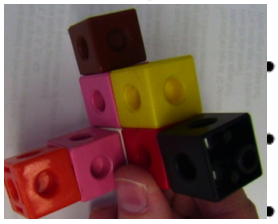

Top Mat Plan

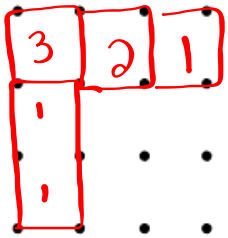

Left

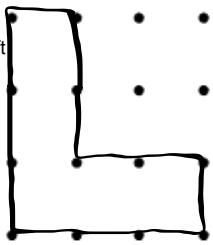

Front

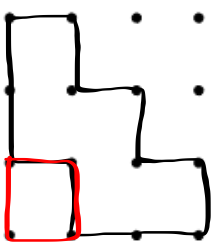

Right

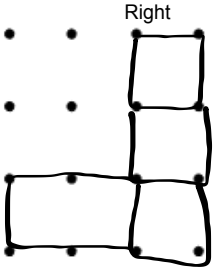

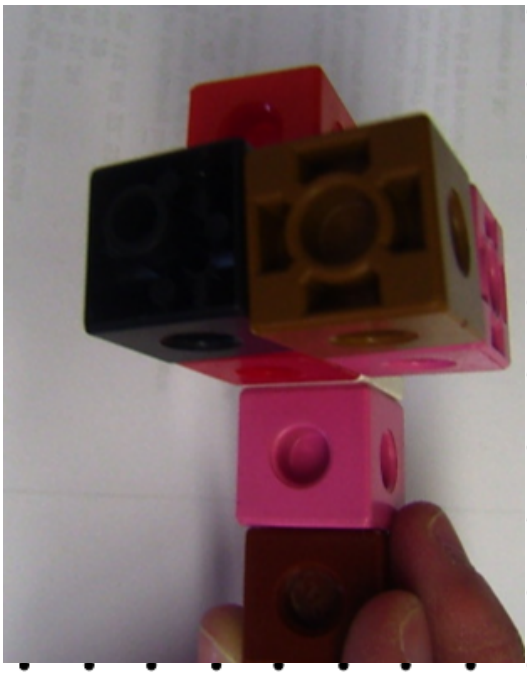

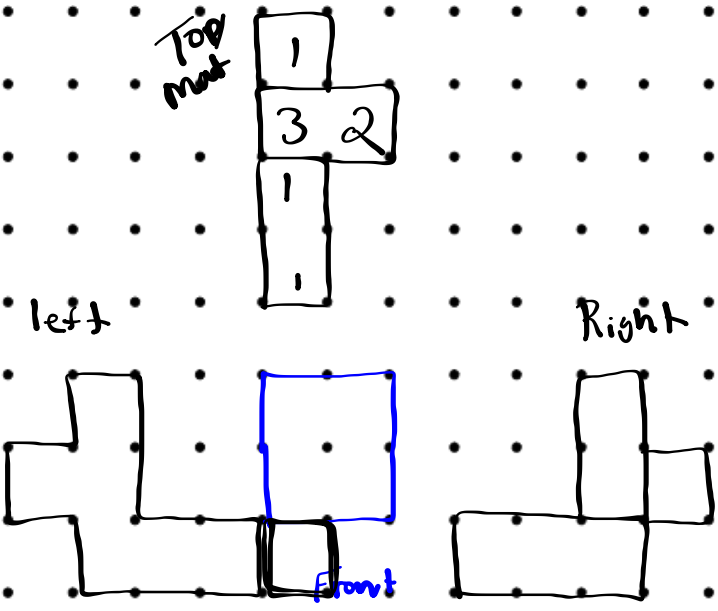
Top
Mat
1
3
2
1
1
left
Right
Front

Class/Homework

Worksheet 1

#1, #2, #4

~~Page 437 # 4(a,b,c)~~

Draw Left, Front, Right and Top and Mat Plans.

4a

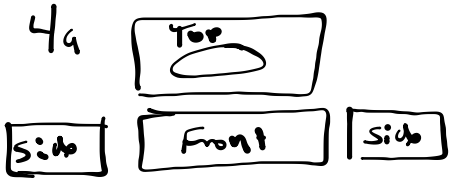

b)

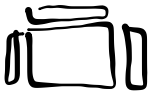

c)

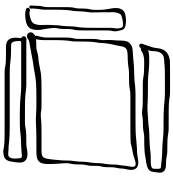

Attachments

WS 1 Sketching Views of Objects.pdf