RAINBOW FACTORS

Name _____

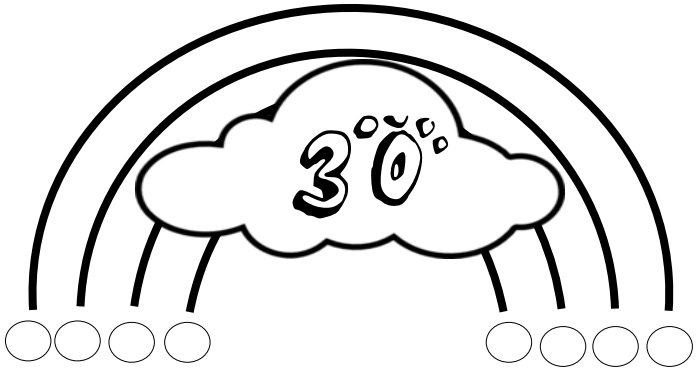

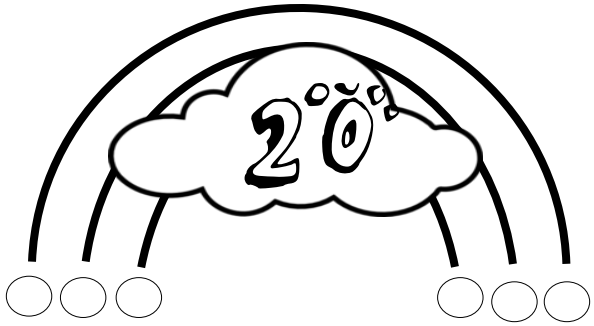

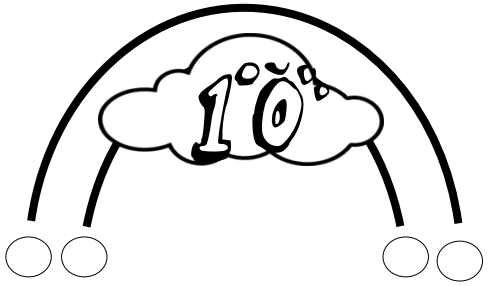

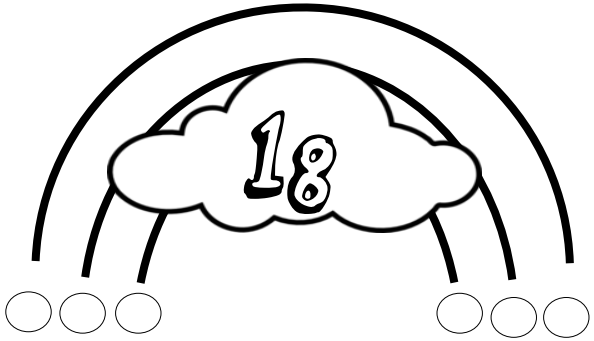

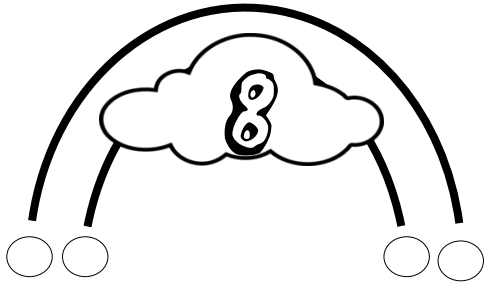

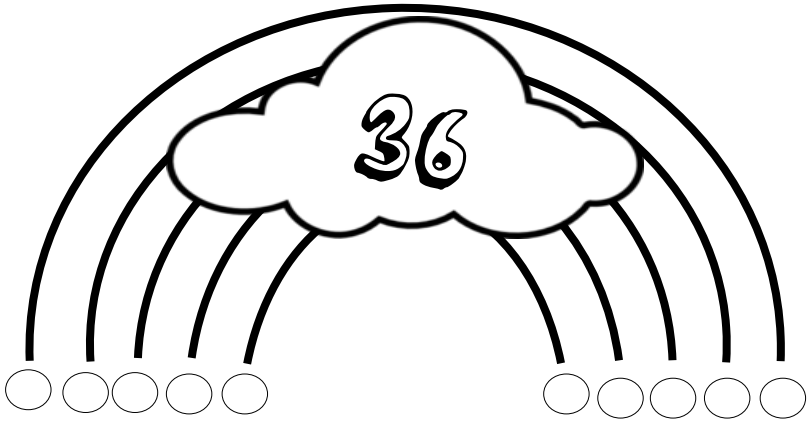

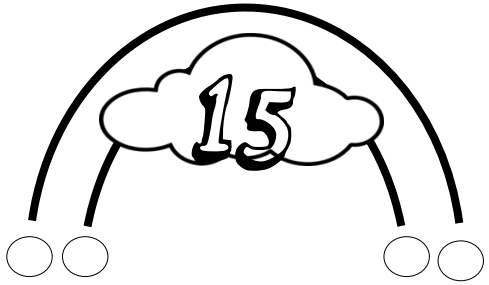

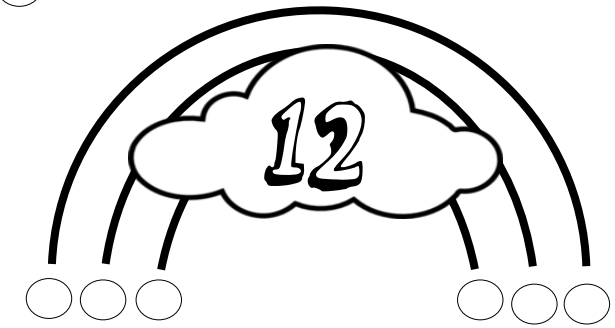

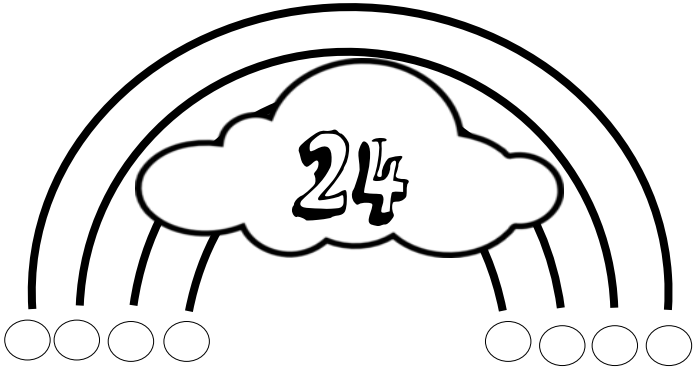

Directions: Complete each rainbow by writing the factor pairs for each number in the circles.

Name _____

RAINBOW FACTORS

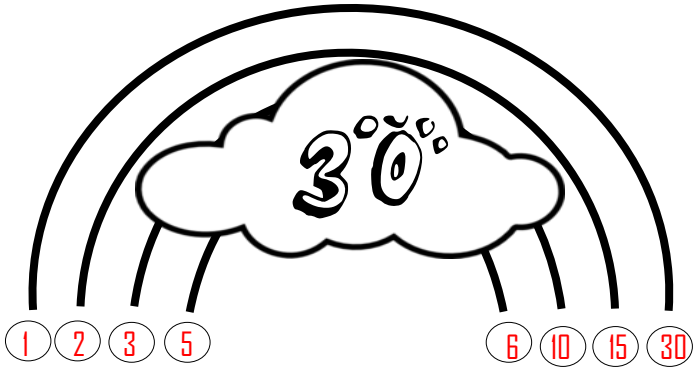

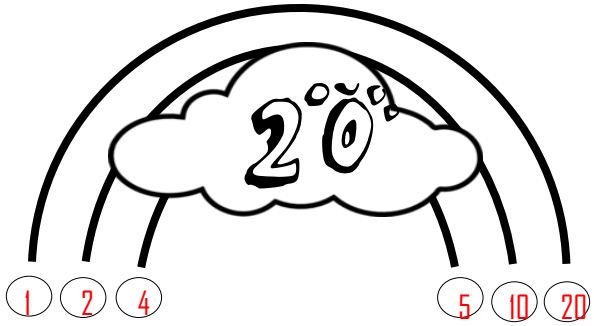

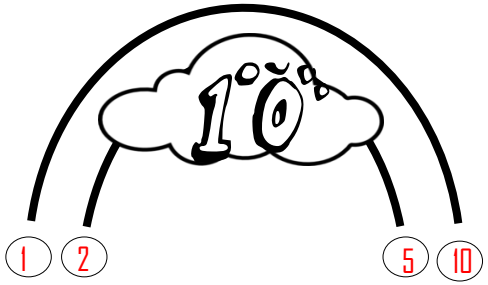

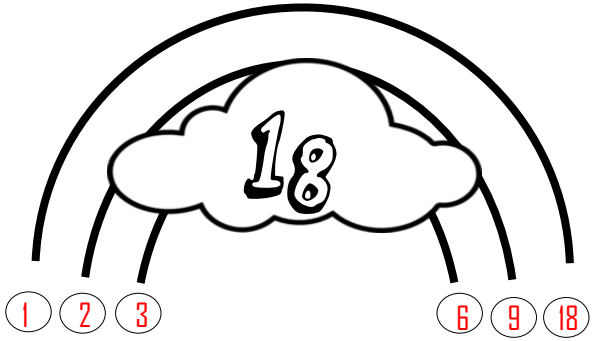

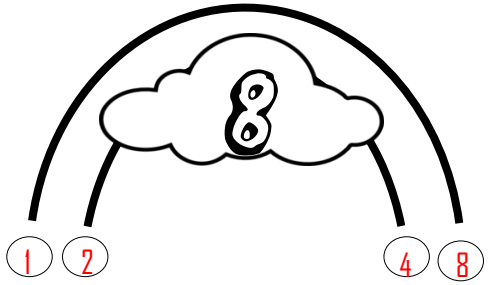

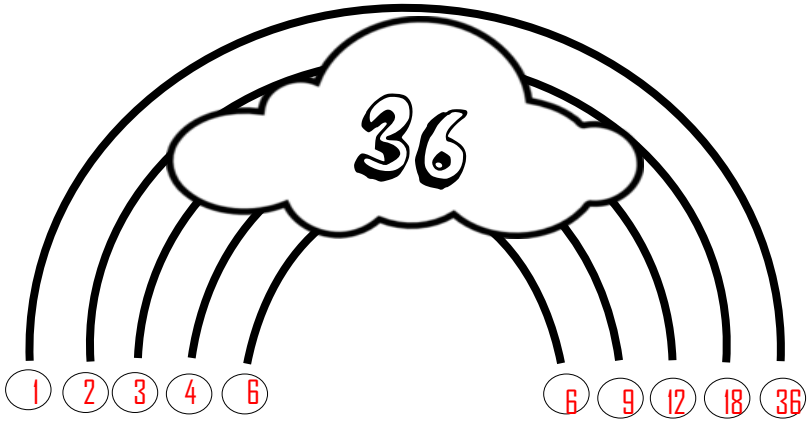

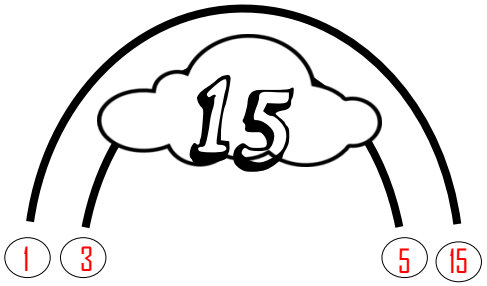

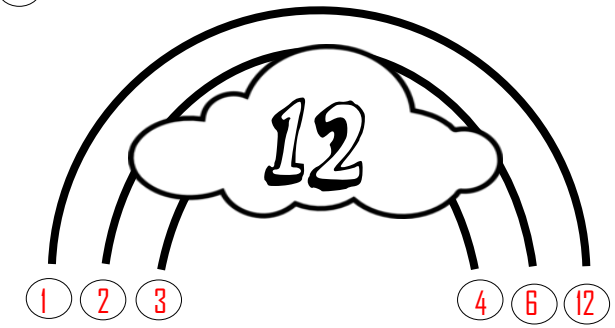

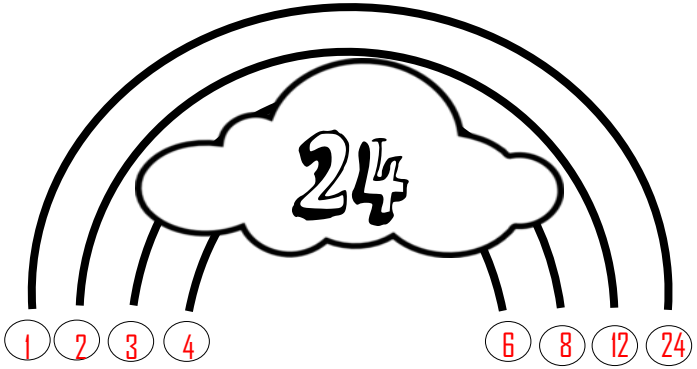

Directions: Complete each rainbow by writing the factor pairs for each number in the circles.